ΟΝΟΜΑ: _____

Μαθηματικά 4η Ενότητα

25. Οι αριθμοί μέχρι το 50 (2)

1.

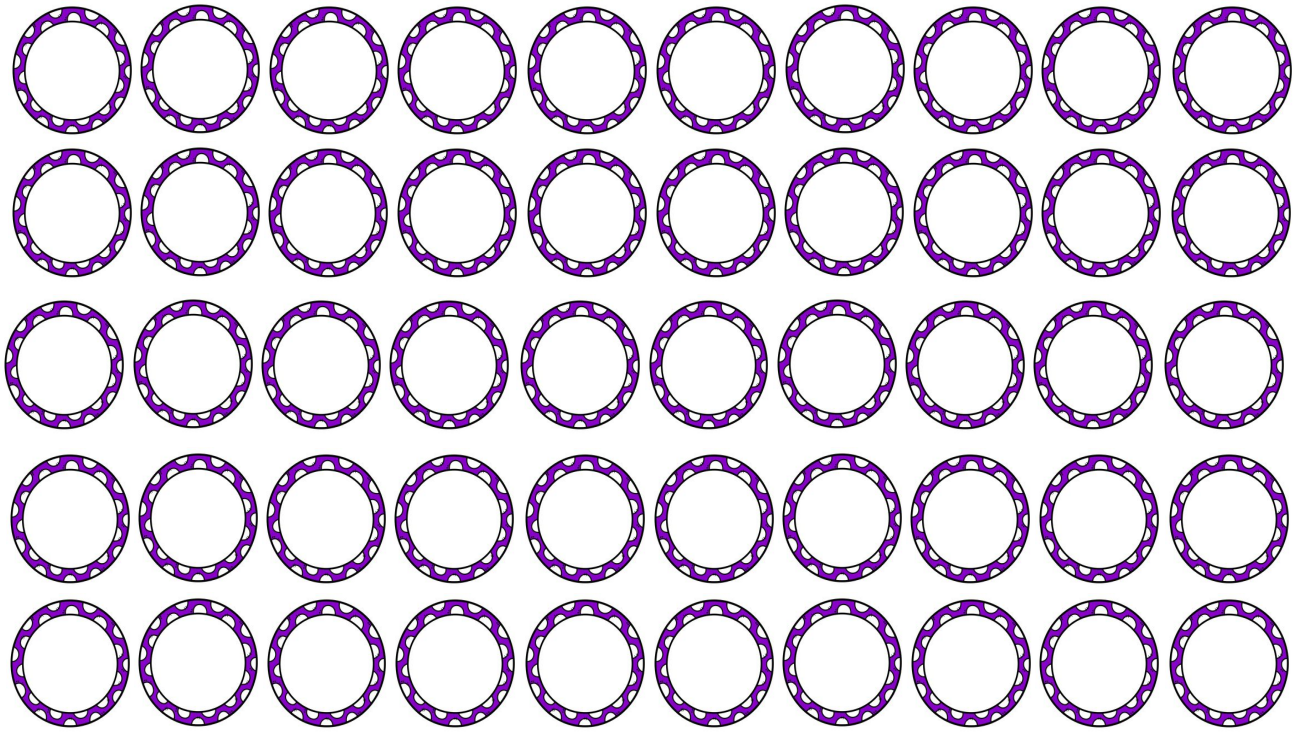

Γράφω τους αριθμούς από το 1 έως το 50.

2.

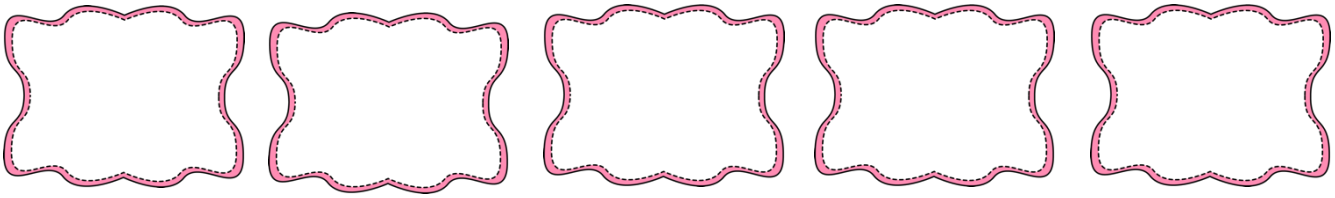

Μετρώ 10 - 10 μέχρι το 50.

3.

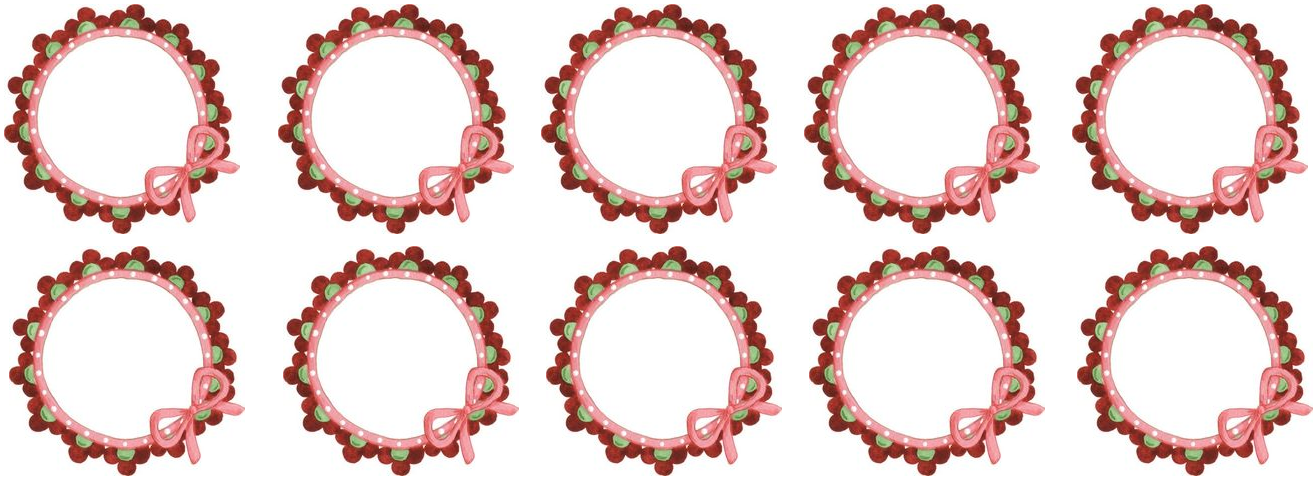

Μετρώ 5 - 5 μέχρι το 50.

4. Βρίσκω πόσα είναι όλα κάθε φορά, όπως το παράδειγμα.

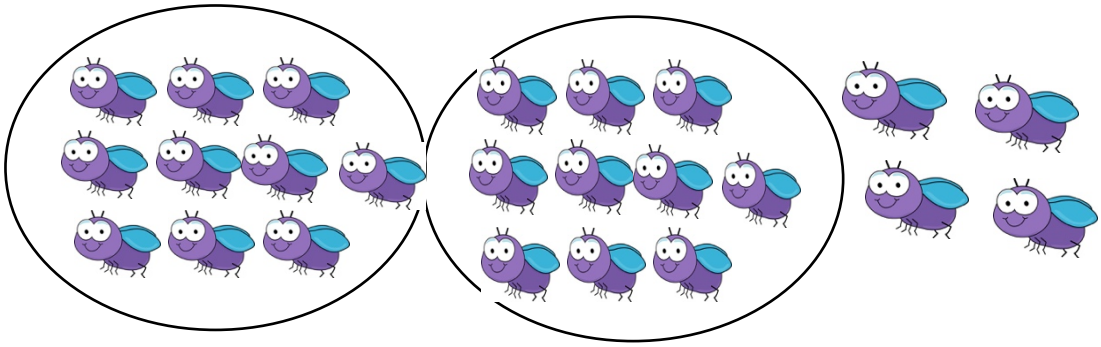

10 + 10 + 4 = ____

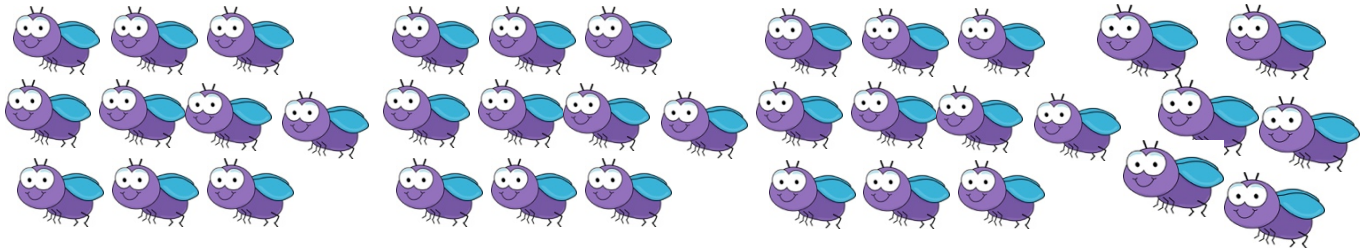

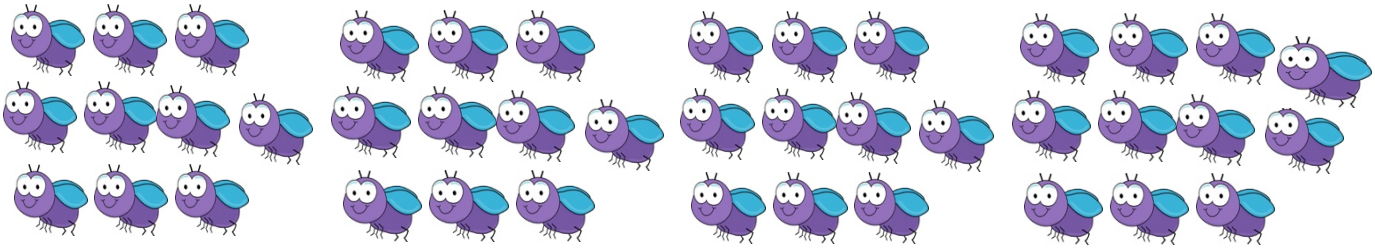

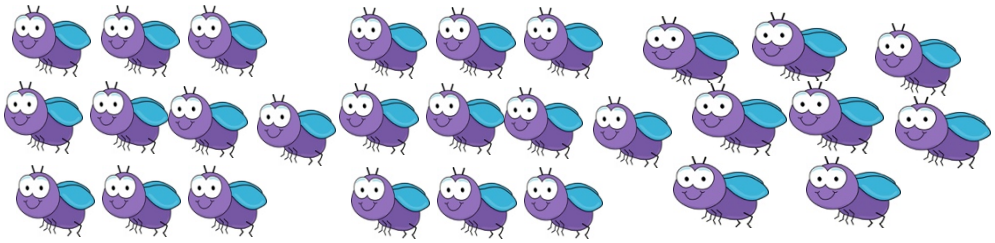

5. Μπορείς να βρεις τον αριθμό;

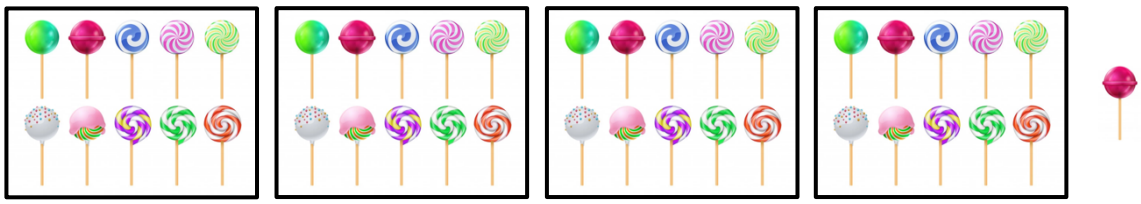

____ + ____ + ____ + ____ + ____ = ____

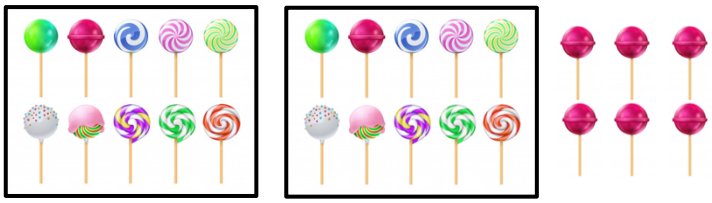

____ + ____ + ____ = ____

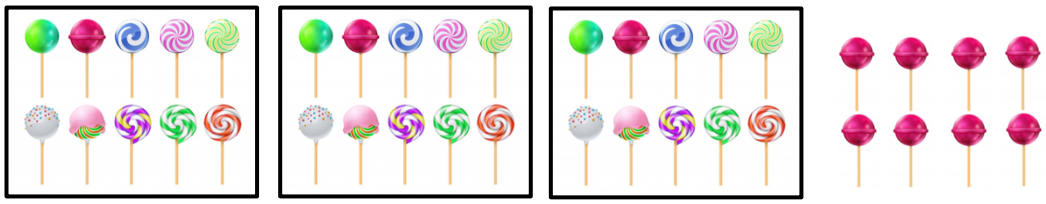

____ + ____ + ____ + ____ = ____

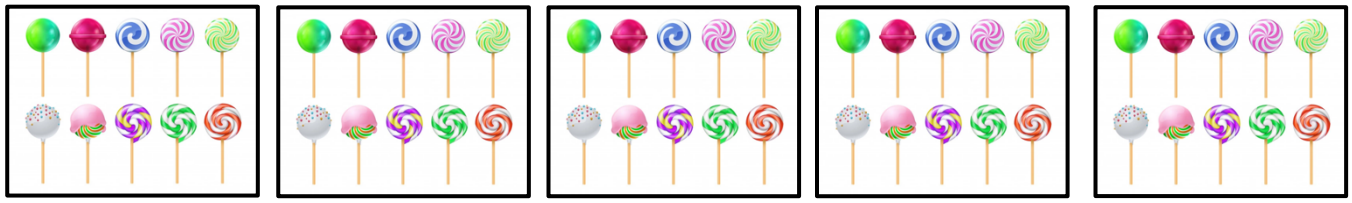

____ + ____ + ____ + ____ + ____ = ____