Όνομα:

Οι αριθμοί από το 0 ως το 50, κεφ. 25

Μετράω από το 1 ως το 50.

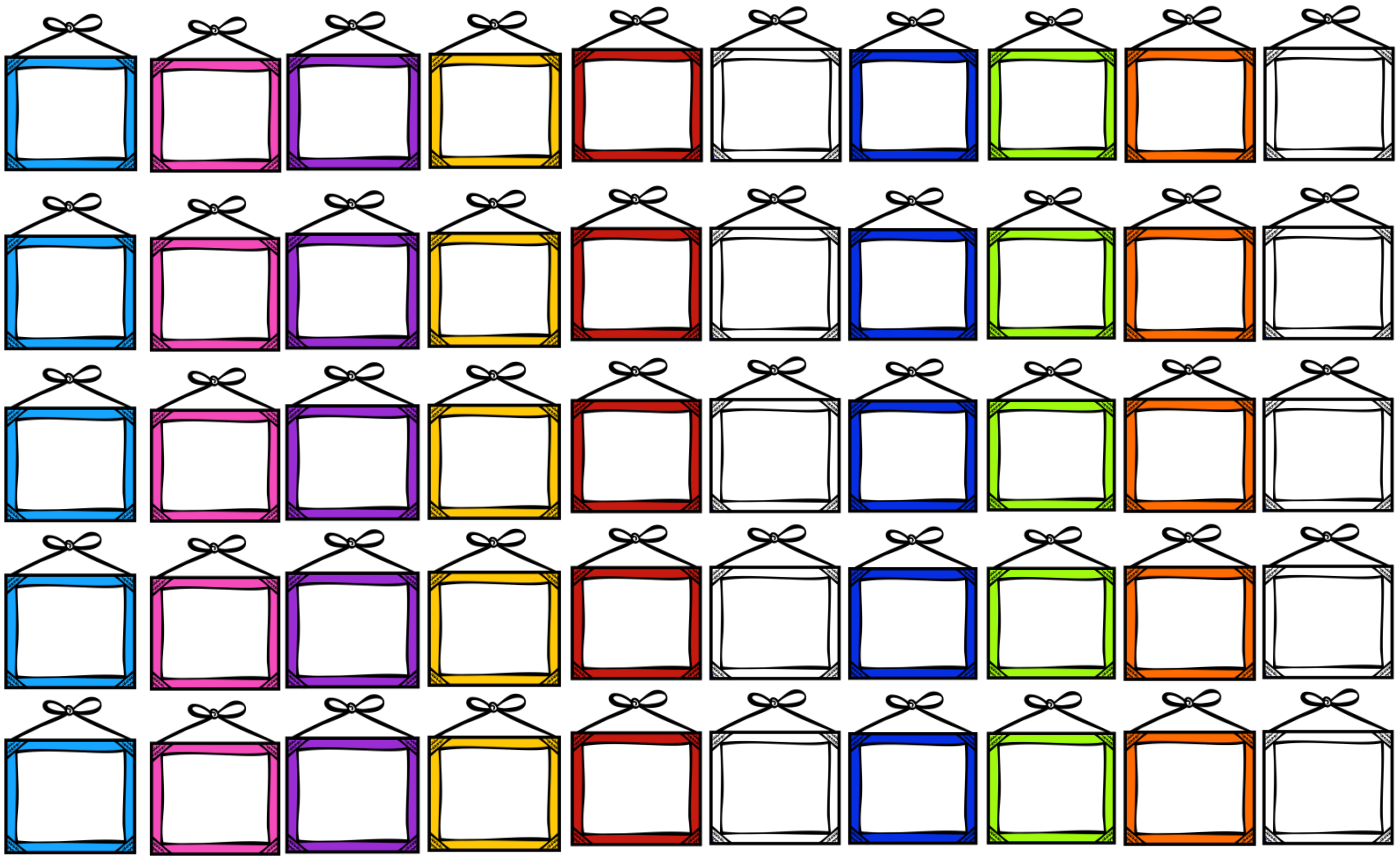

Μετράω 2-2 από το 0 ως το 20.

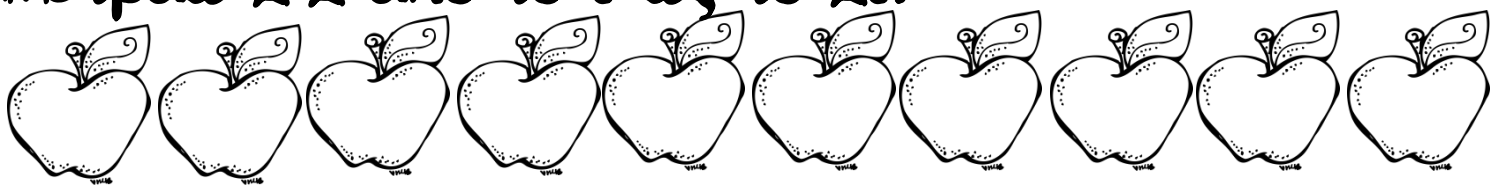

Μετράω 10-10 ως το 50.

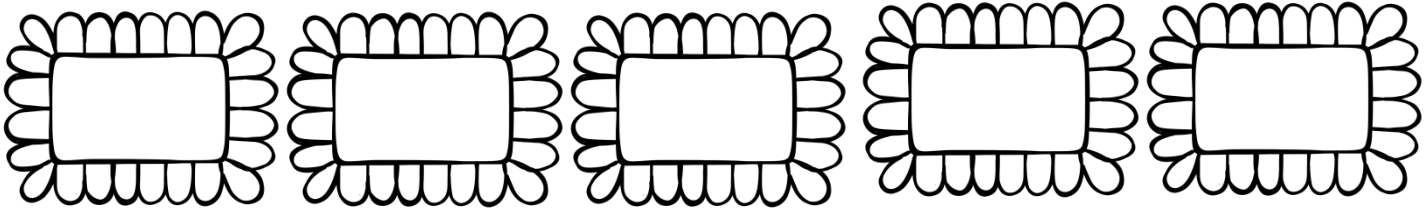

Μετράω 5-5 ως το 50.

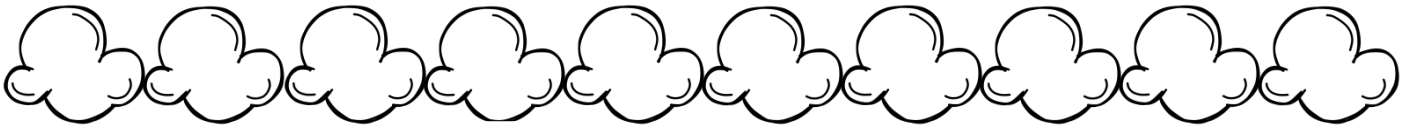

Βάζω σε κύκλο ανά 10 και μετράω.

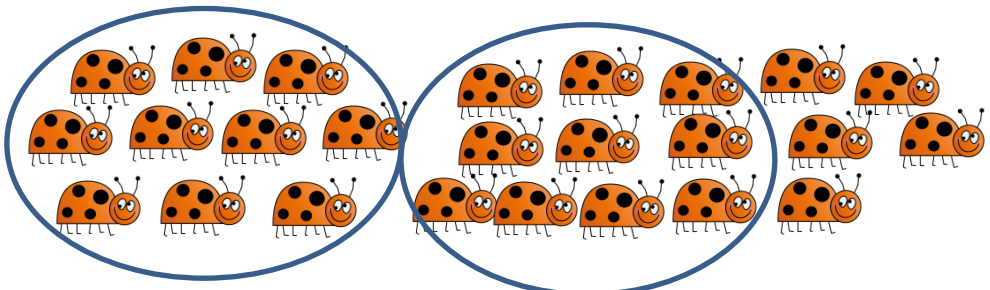

10 + 10 + 5 =

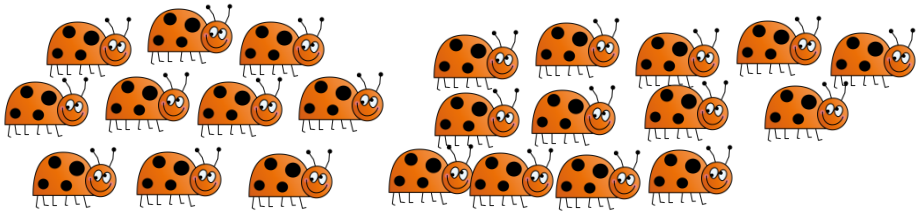

=

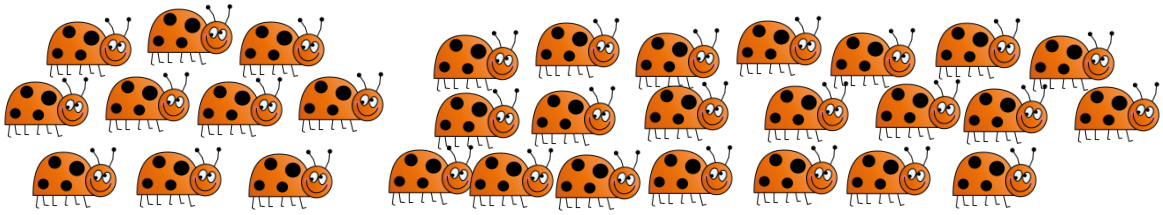

=

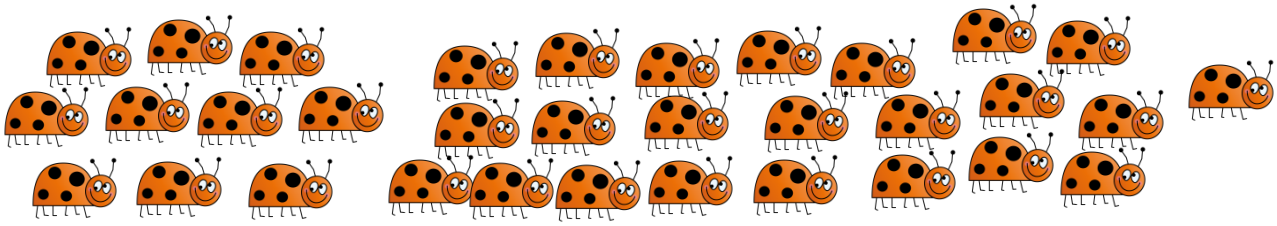

=

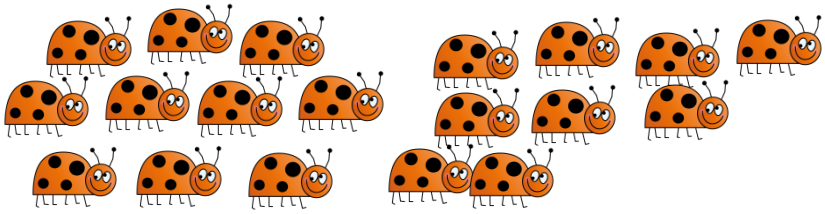

=

Πόσα είναι όλα κάθε φορά;

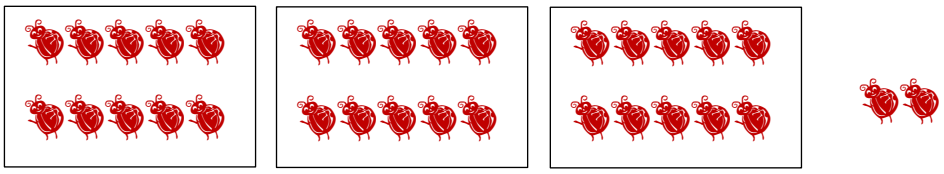

_____+_____+_____+_____=_____

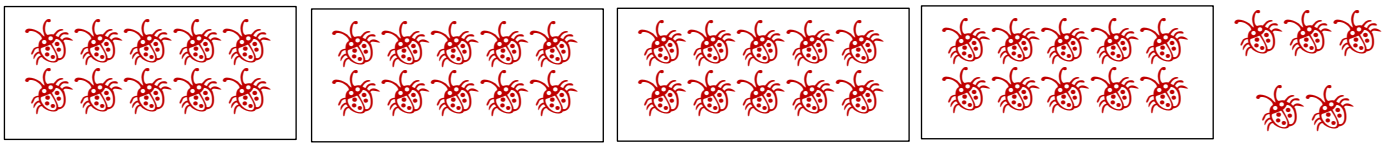

_____+_____+_____+_____+_____=_____

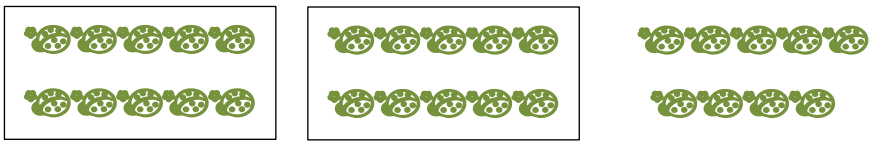

_____+_____+_____=_____

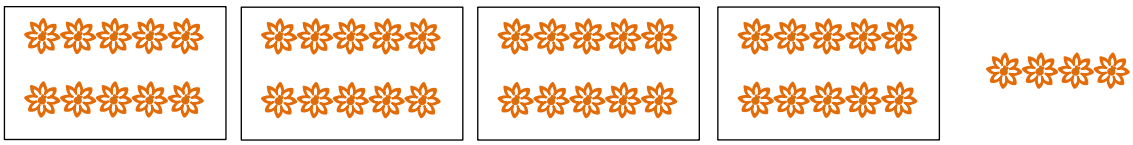

_____+_____+_____+_____+_____=_____

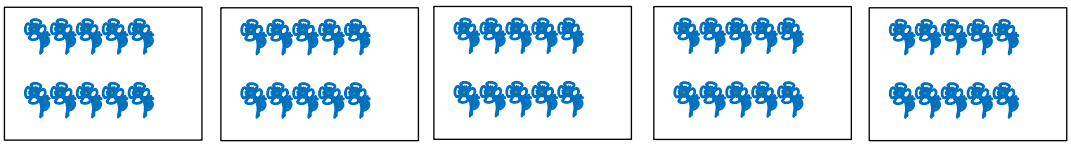

_____+_____+_____+_____+_____=_____

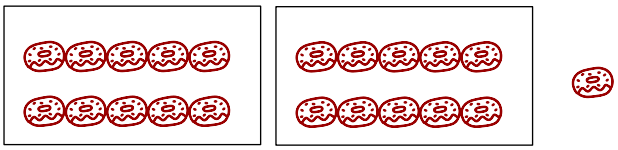

_____+_____+_____=_____

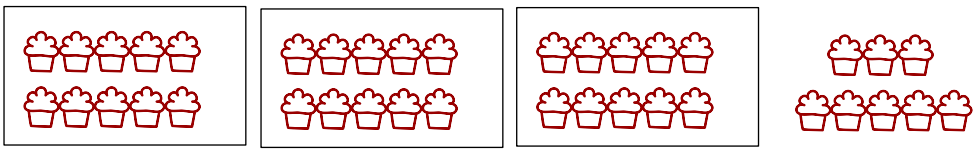

_____+_____+_____+_____=_____

Πόσα είναι όλα κάθε φορά;

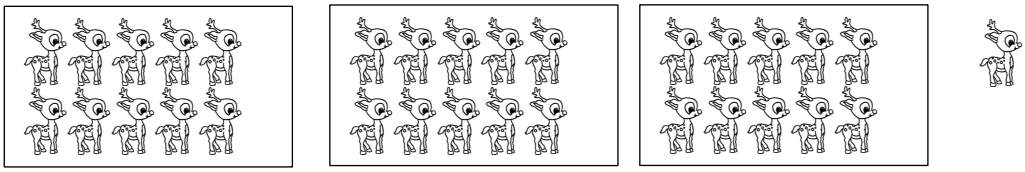

_____+_____+_____+_____=_____

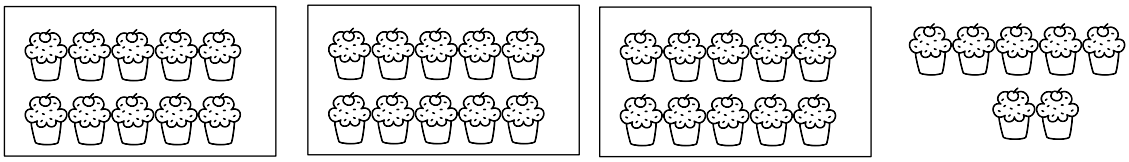

_____+_____+_____+_____=_____

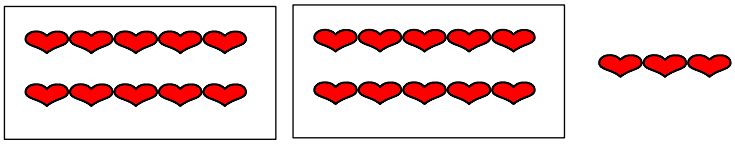

_____+_____+_____=_____

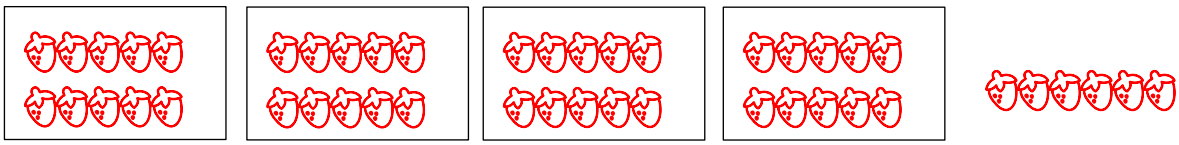

_____+_____+_____+_____+_____=_____

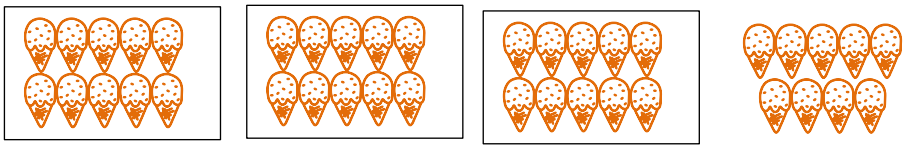

_____+_____+_____+_____=_____

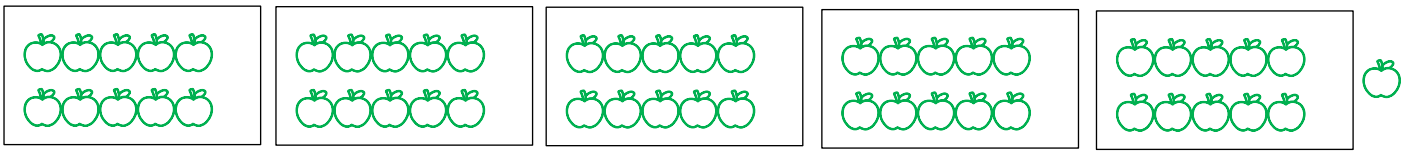

_____+_____+_____+_____+_____+_____=_____

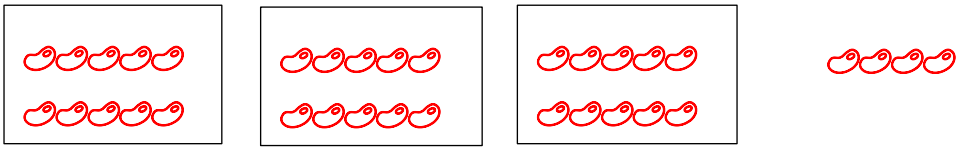

_____+_____+_____+_____=_____

Μετράω από το 1 ως το 50.

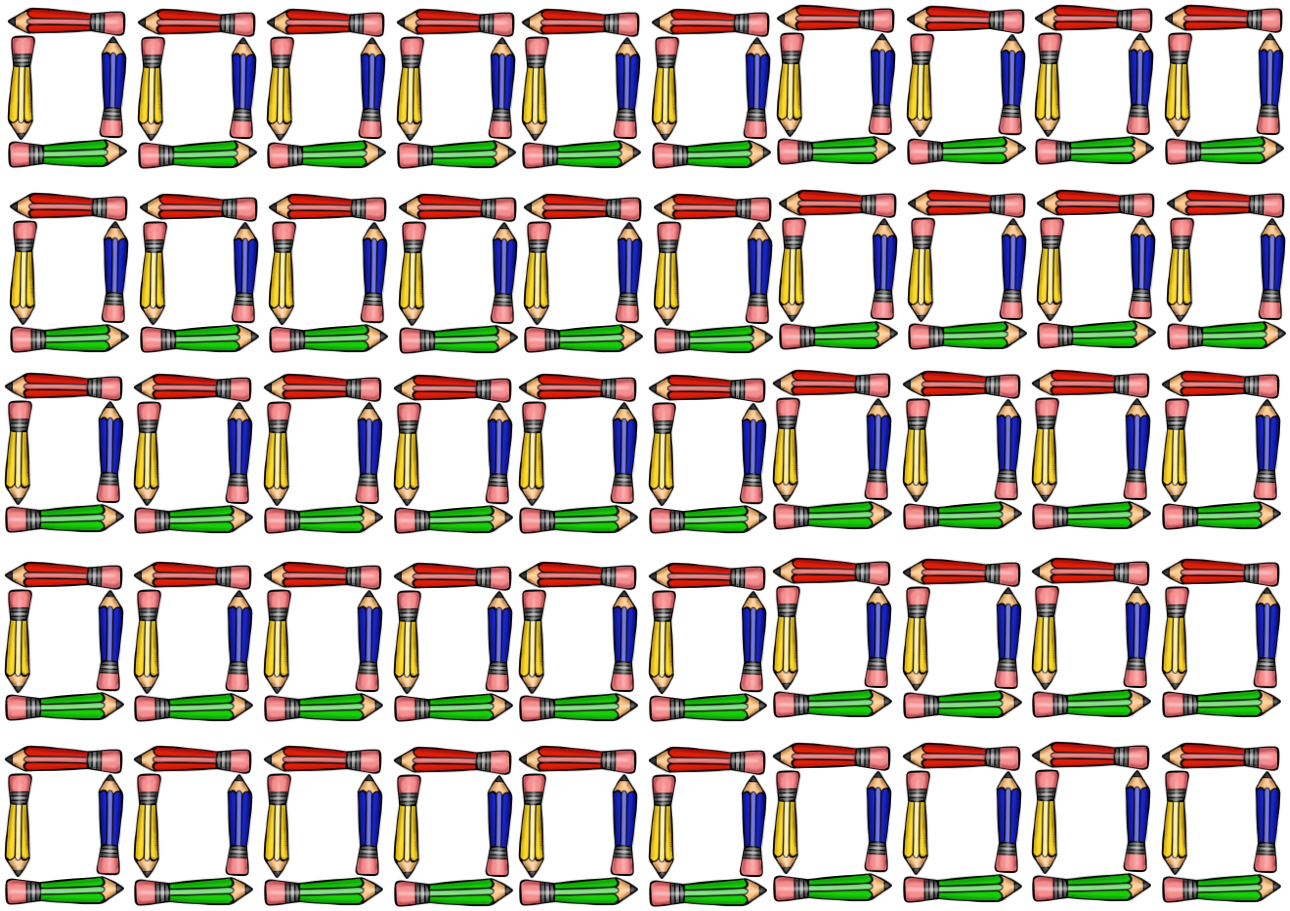

Μετράω 10-10 ως το 50.

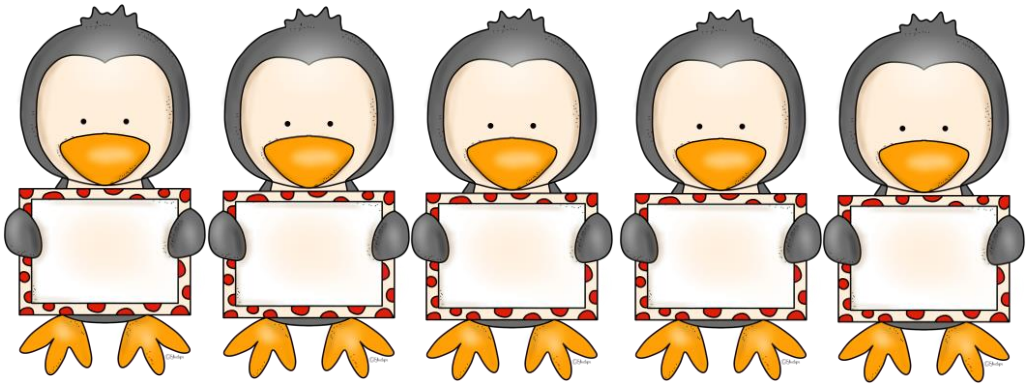

Μετράω 5-5 ως το 50.

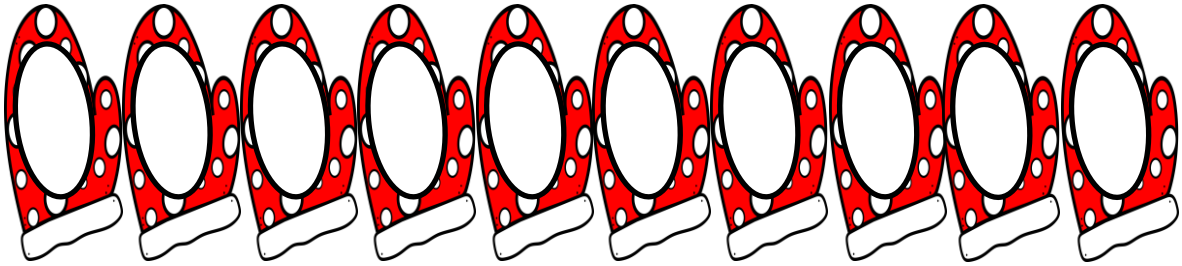

Συνεχίζω να μετρώ.

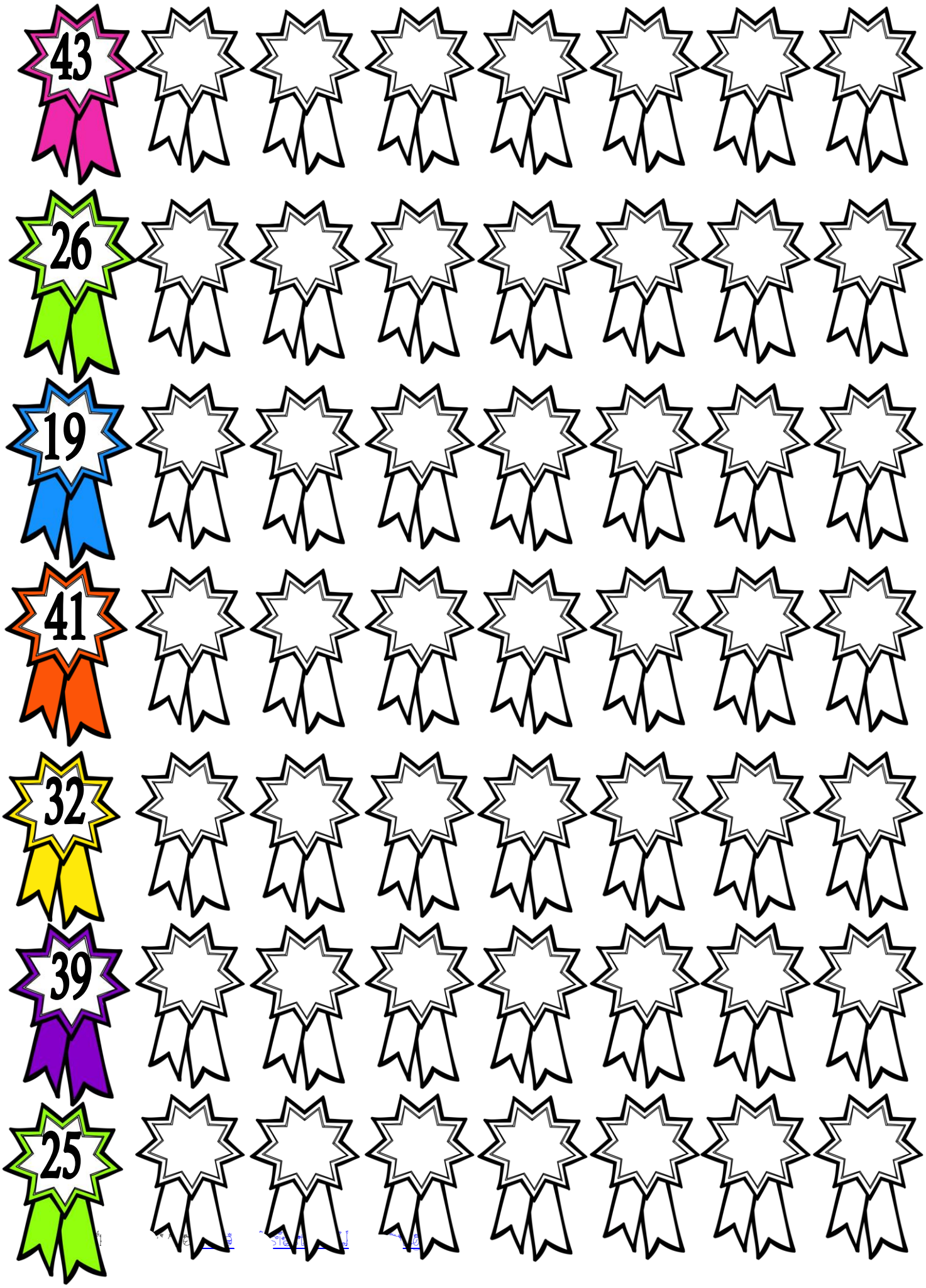

Βρίσκω τον αριθμό πριν και μετά.

29 ○ ○

30 ○ ○

43 ○ ○

28 ○ ○

50 ○ ○

40 ○ ○

41 ○ ○

19 ○ ○

Ποια είναι τα πιο πολλά; (< , > , =)

29 ○ 26

43 ○ 43

50 ○ 49

45 ○ 48

27 ○ 27

38 ○ 30

39 ○ 20

50 ○ 50

34 ○ 29

49 ○ 29

32 ○ 32

40 ○ 38

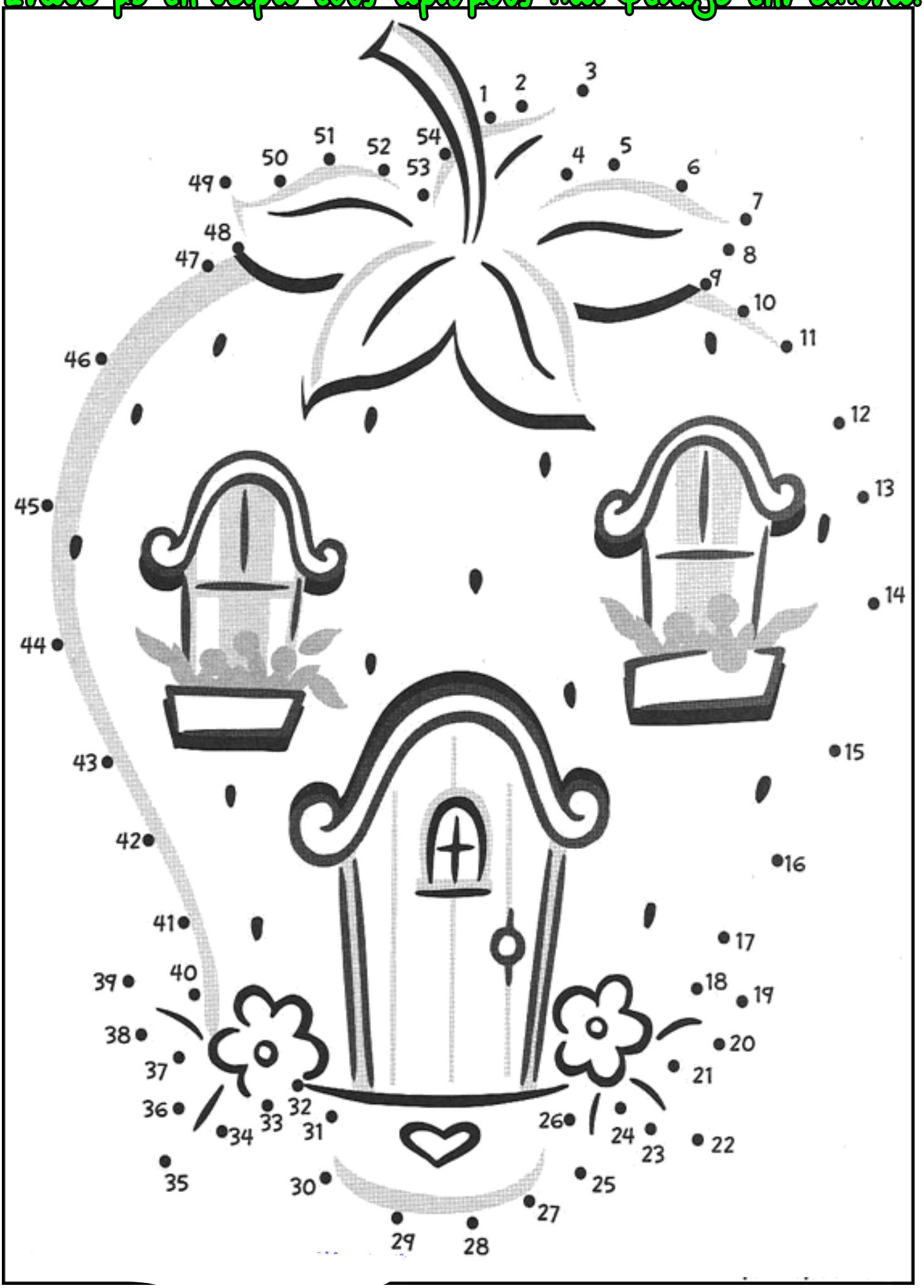

Graphics

Ένωσε με τη σειρά τους αριθμούς και φτιάξε την εικόνα.

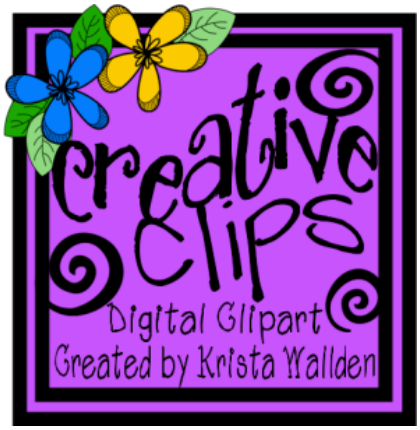
creative clips
Digital Clipart
Created by Krista Wallden

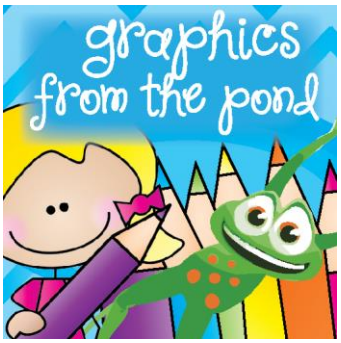
graphics from the pond

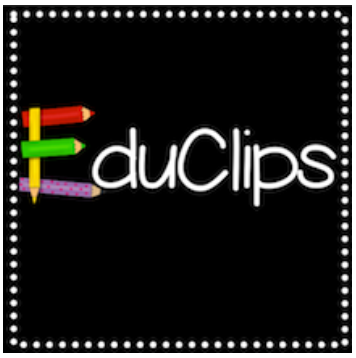
EduClips

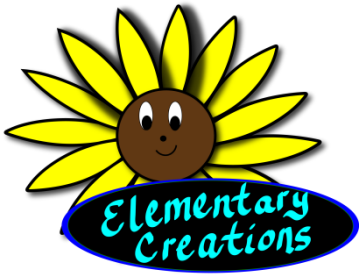
Elementary Creations

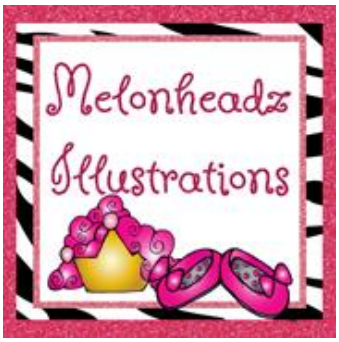
Melonheadz Illustrations